Haz las agujas de las horas de color rojo y las de los minutos de color azul.

Nombre:

Fecha:

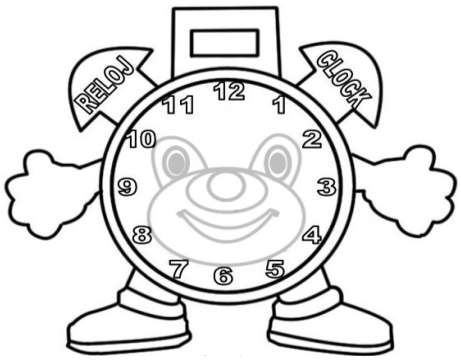

5 : 30

Son las

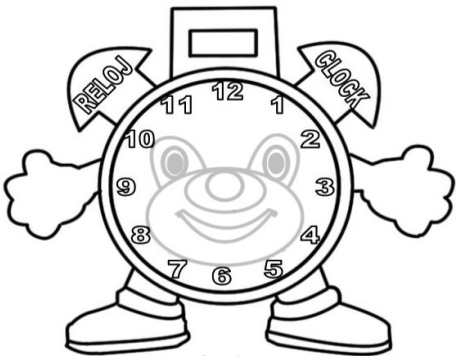

7 : 00

Son las

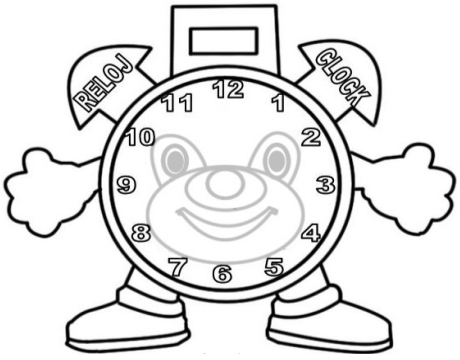

4 : 00

Son las

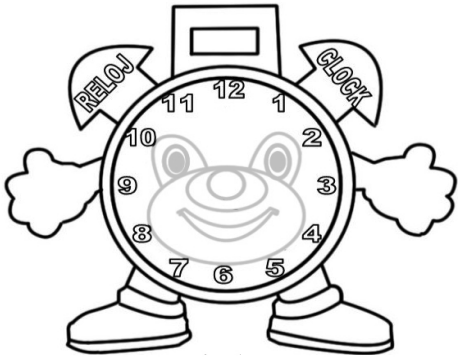

4 : 30

Son las

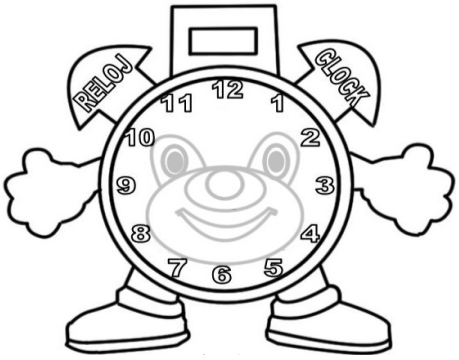

10 : 00

Son las

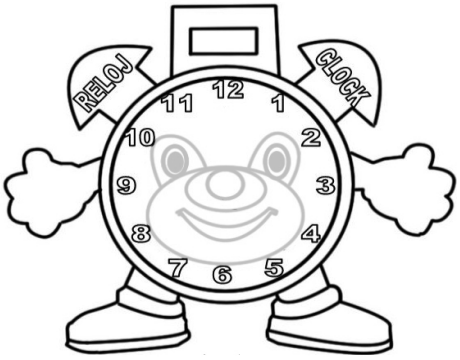

9 : 00

Son las

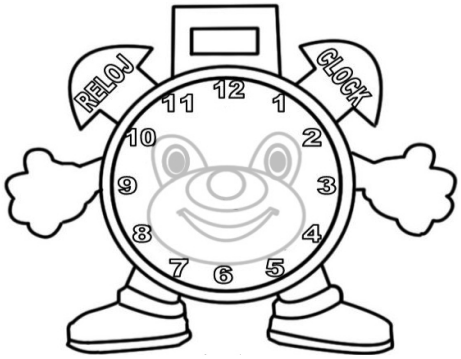

3 : 30

Son las

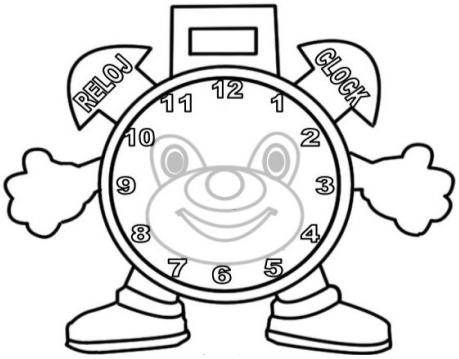

5 : 30

Son las

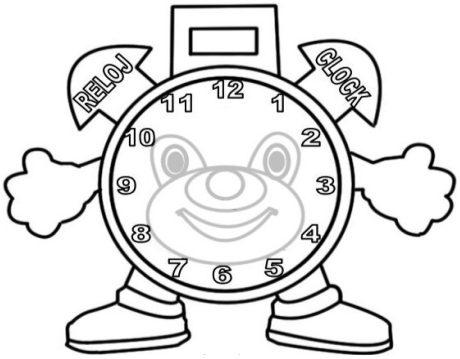

6 : 30

Son las